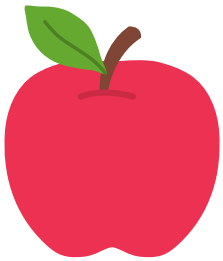

Name: _____

Representing The Numbers Using Ten Frames

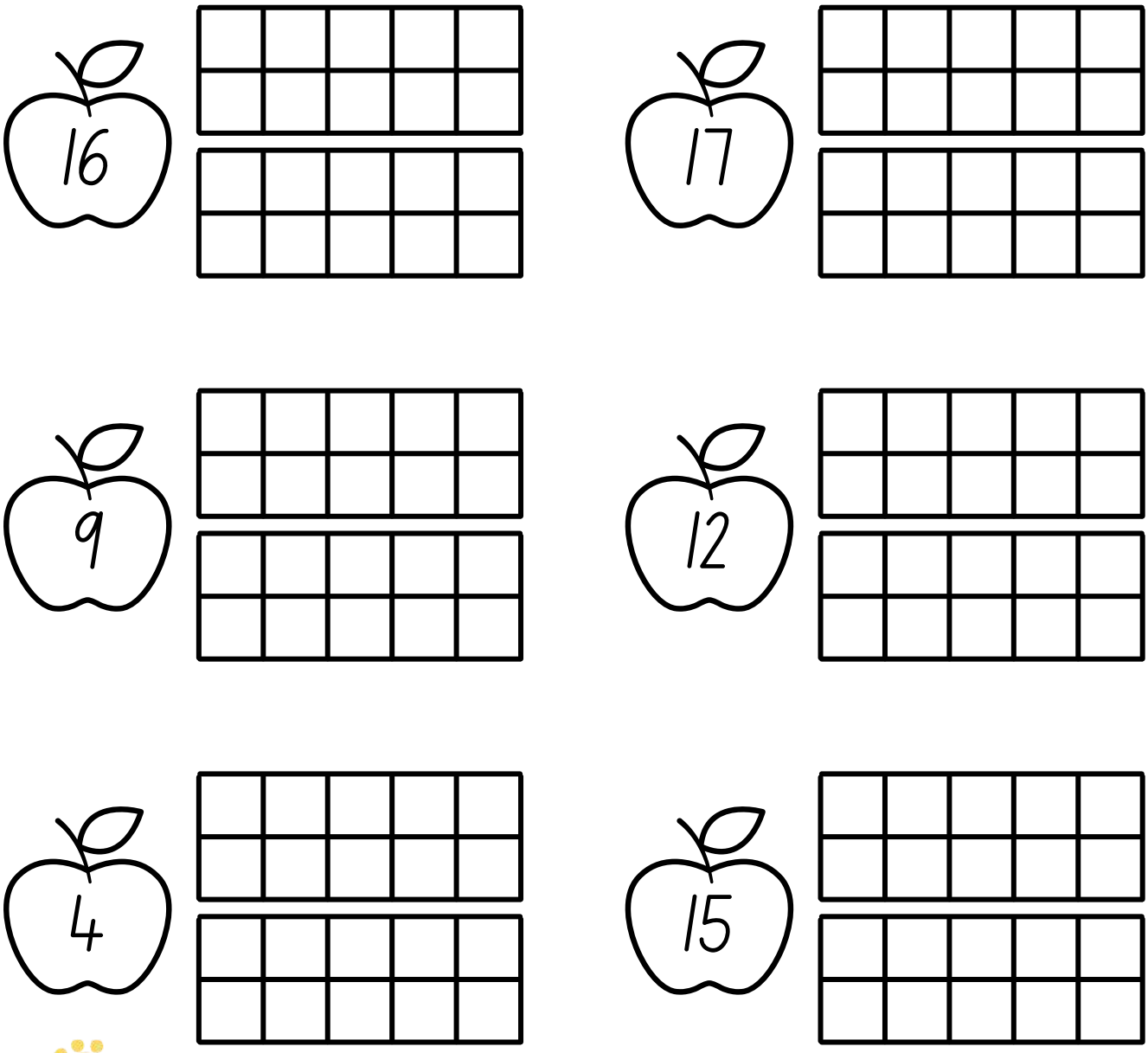

Directions: Fill in the ten frame to match the number shown on the apple.

MoM's Equation
MoMsequation.com

www.MoMsequation.com

Name: _____

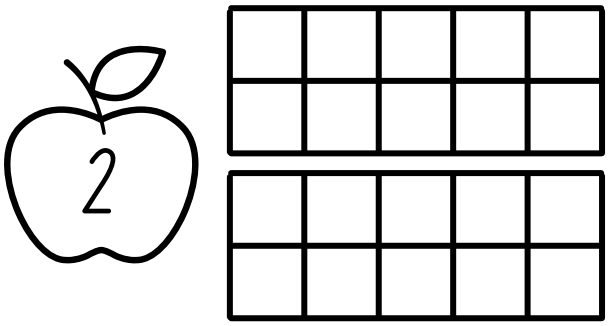

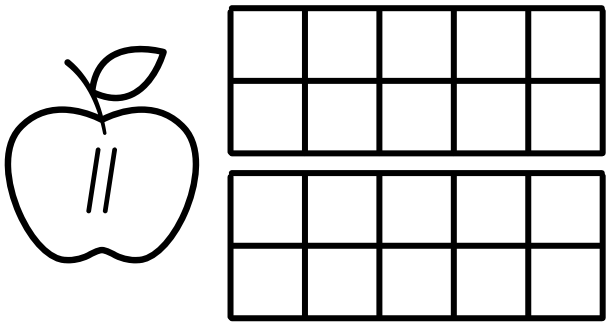

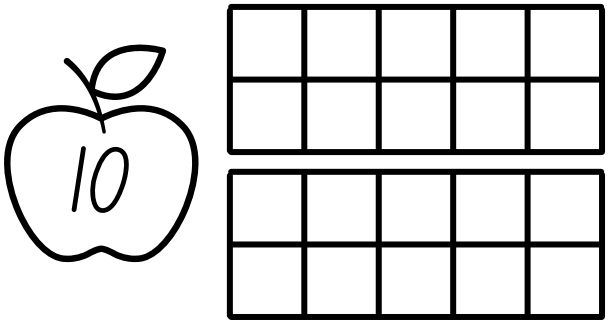

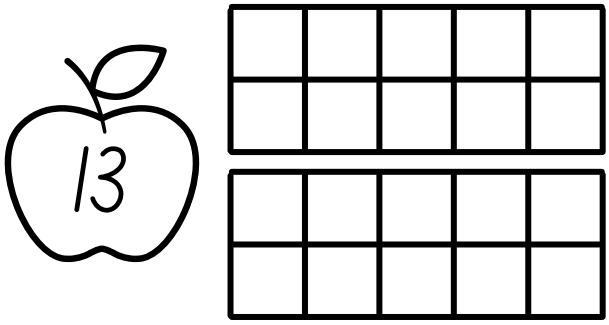

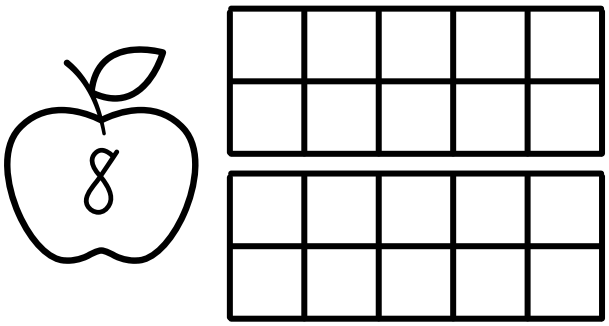

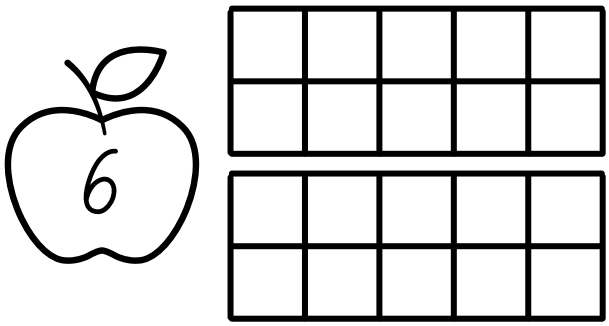

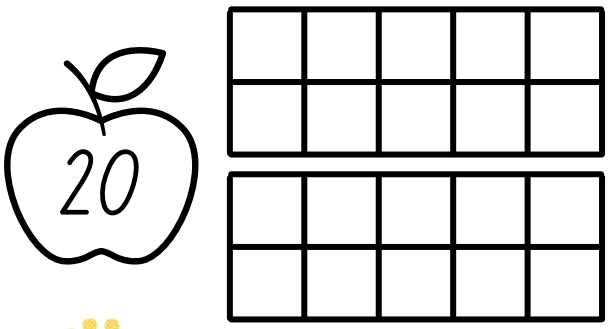

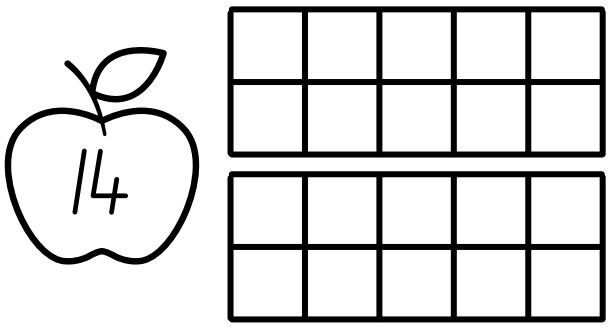

MoM's Equation...
MoMsequation.com

www.MoMsequation.com

Name: _____

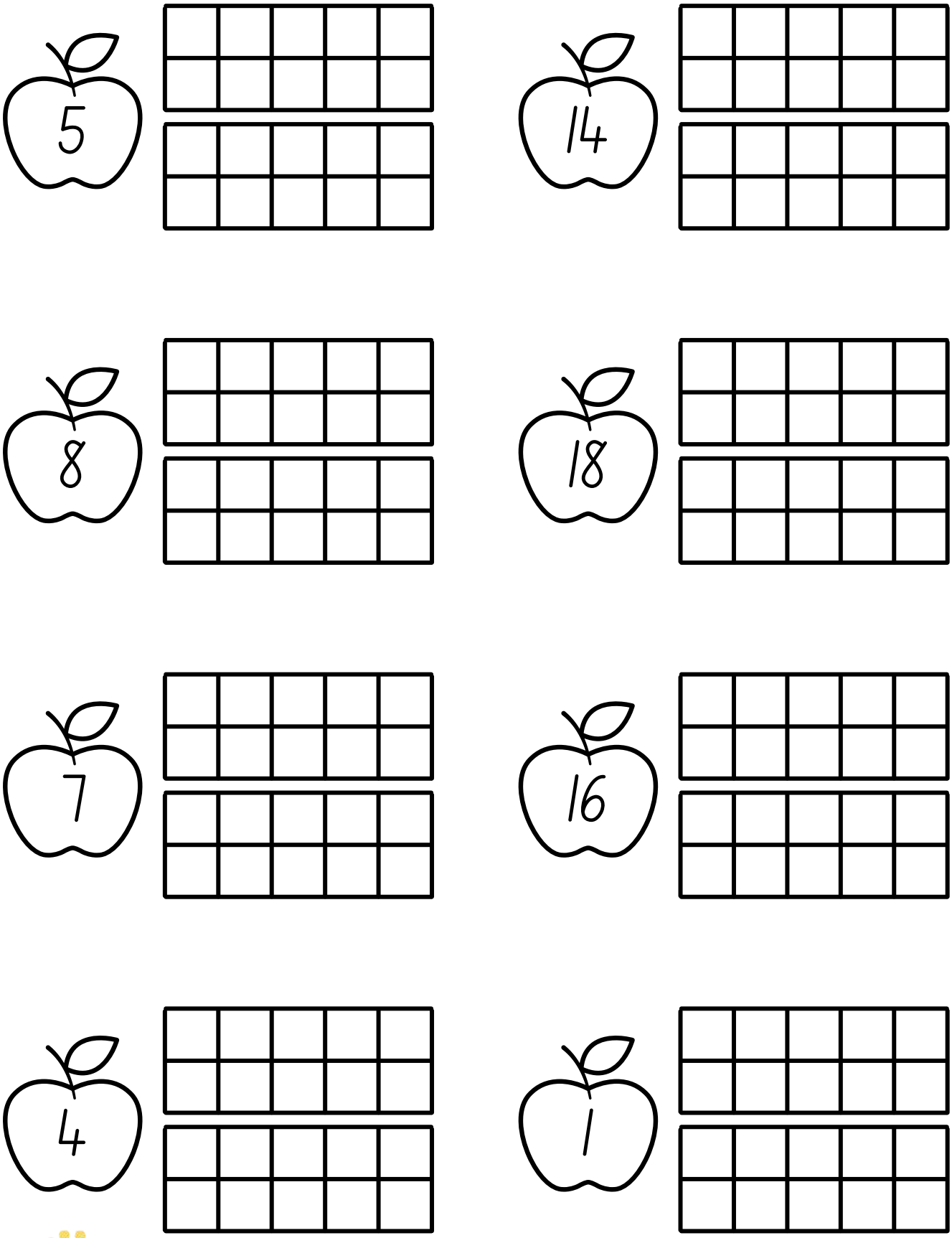

MoM's Equation...
MoMsequation.com
www.MoMsequation.com