Name-.....

Cupcake Additions

Directions-Add the cupcakes and write the correct answer in the box

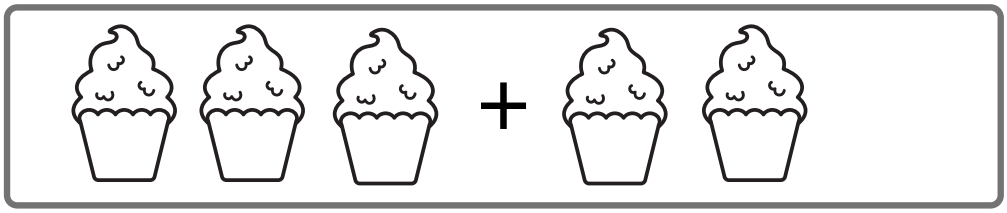

= ☐

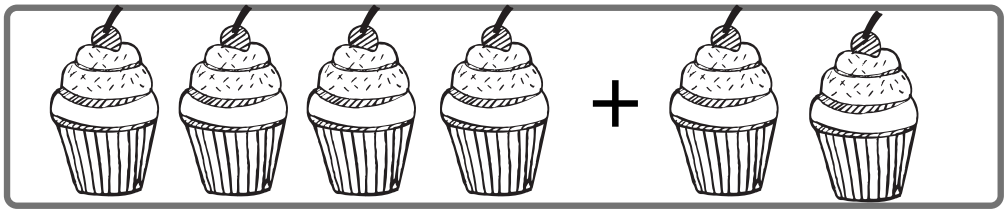

= ☐

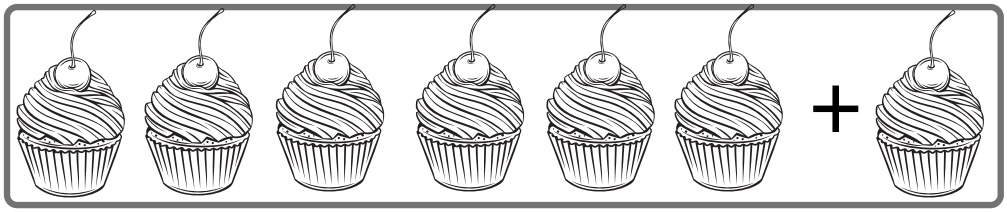

= ☐

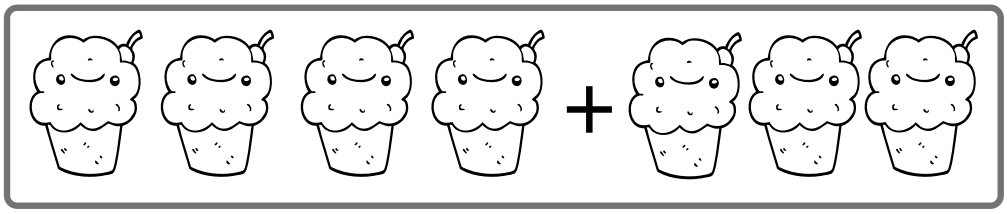

= ☐

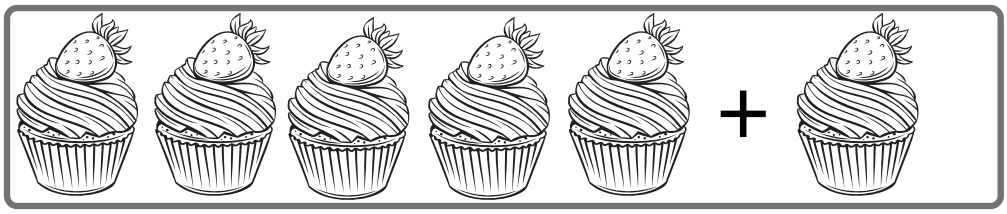

= ☐

Name-.....

Cupcake Additions

Directions-Add the cupcakes and write the correct answer in the box

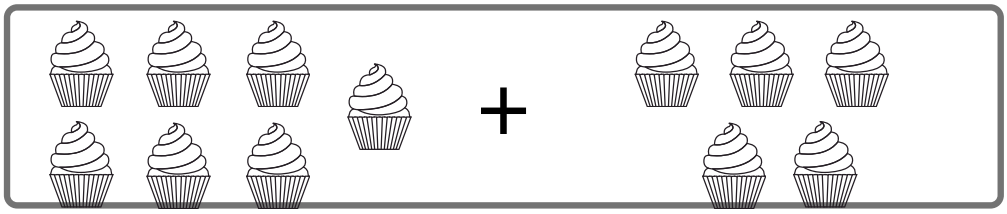

= ☐

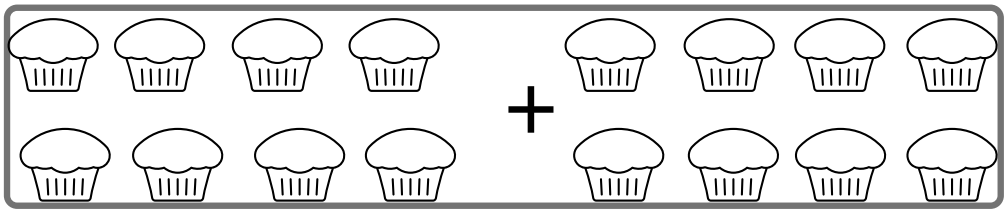

= ☐

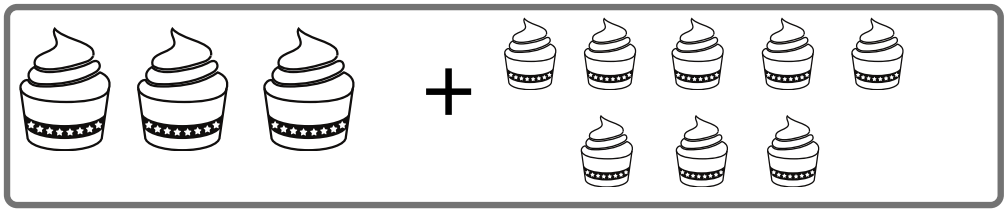

= ☐

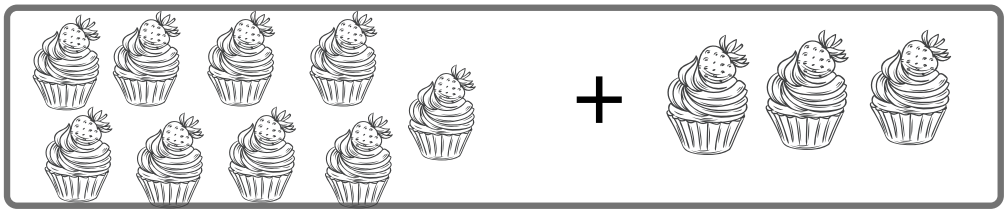

= ☐

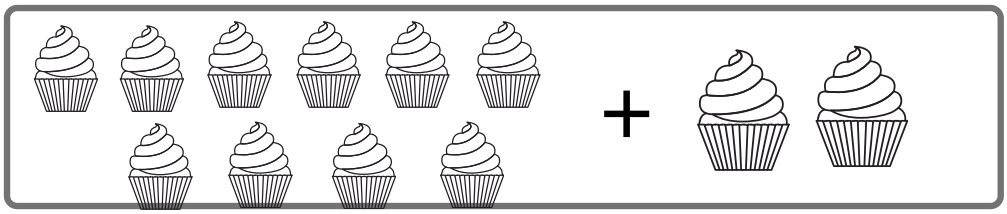

= ☐